Mathématiques - *Géométrie*

Les triangles

Tracer un triangle à partir de ses mesures.

Instruments

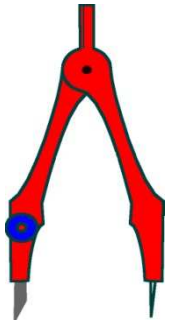

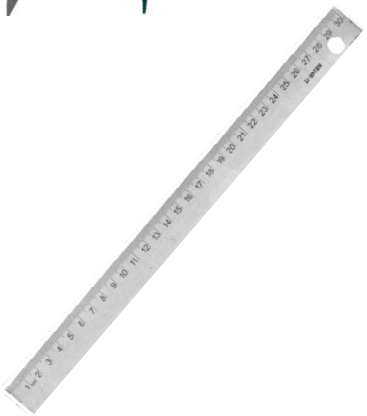

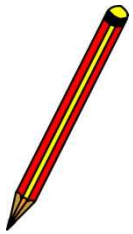

Construisons un triangle isocèle ABC, tel que AB = 3 cm, AC = 5 cm et BC = 5 cm.

J'ai utilisé un logiciel de géométrie…

Instruments

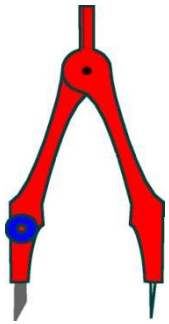

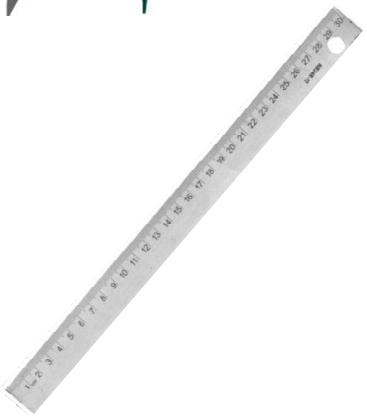

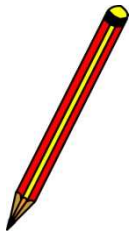

Construisons un triangle isocèle ABC, tel que AB = 3 cm, AC = 5 cm et BC = 5 cm.

Pour le premier côté, je trace un segment de 3 cm.

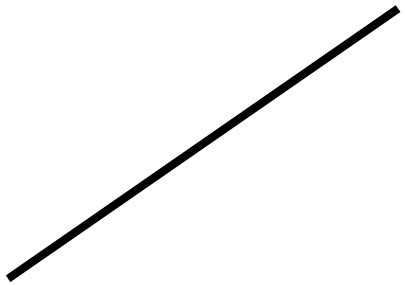

Instruments

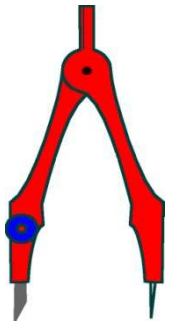

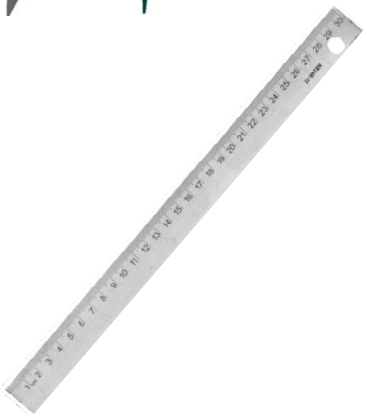

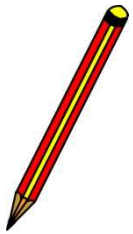

Construisons un triangle isocèle ABC, tel que AB = 3 cm, AC = 5 cm et BC = 5 cm.

Je nomme les points A et B.

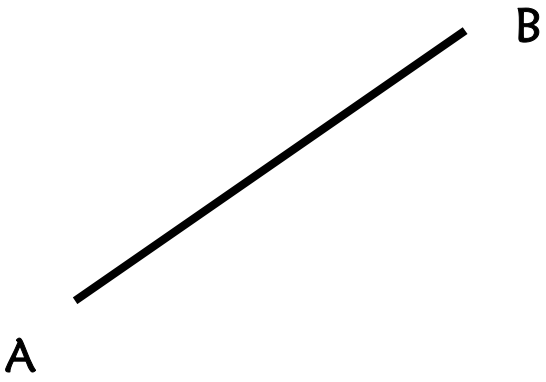

Instruments

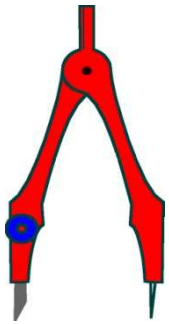

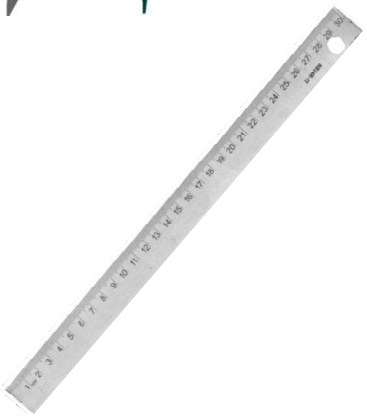

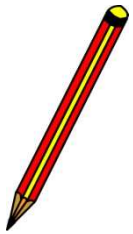

Construisons un triangle isocèle ABC, tel que AB = 3 cm, AC = 5 cm et BC = 5 cm.

Avec mon compas, je prends un écartement de 5 cm.

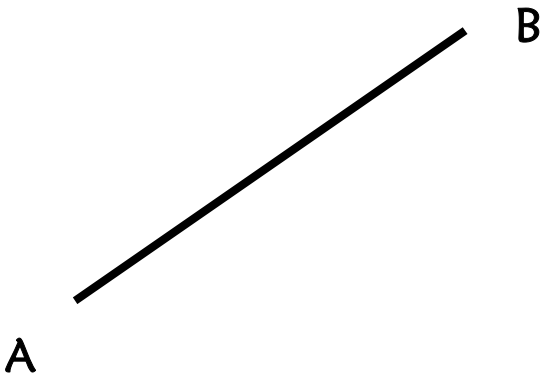

Instruments

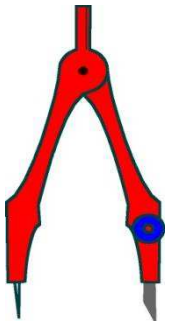

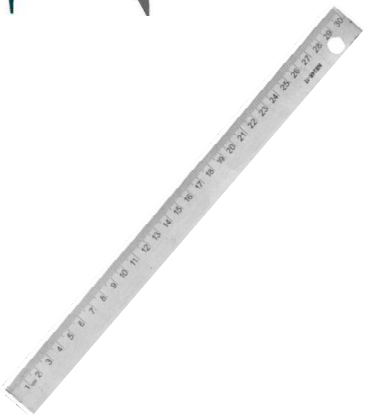

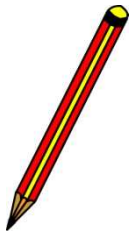

Construisons un triangle isocèle ABC, tel que AB = 3 cm, AC = 5 cm et BC = 5 cm.

Je mets la pointe du compas en A, et je trace un arc de cercle de rayon 5 cm.

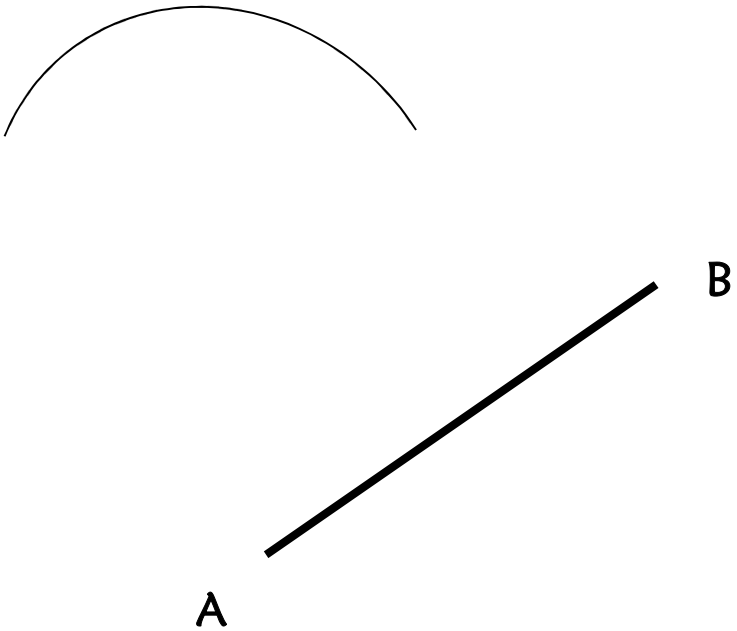

Instruments

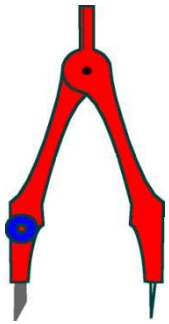

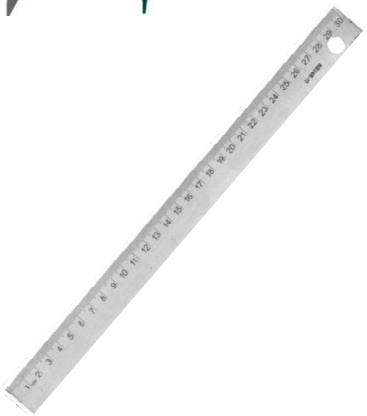

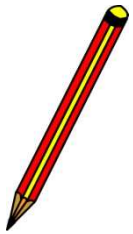

Construisons un triangle isocèle ABC, tel que AB = 3 cm, AC = 5 cm et BC = 5 cm.

Je fais la même chose avec la pointe du compas sur le point B.

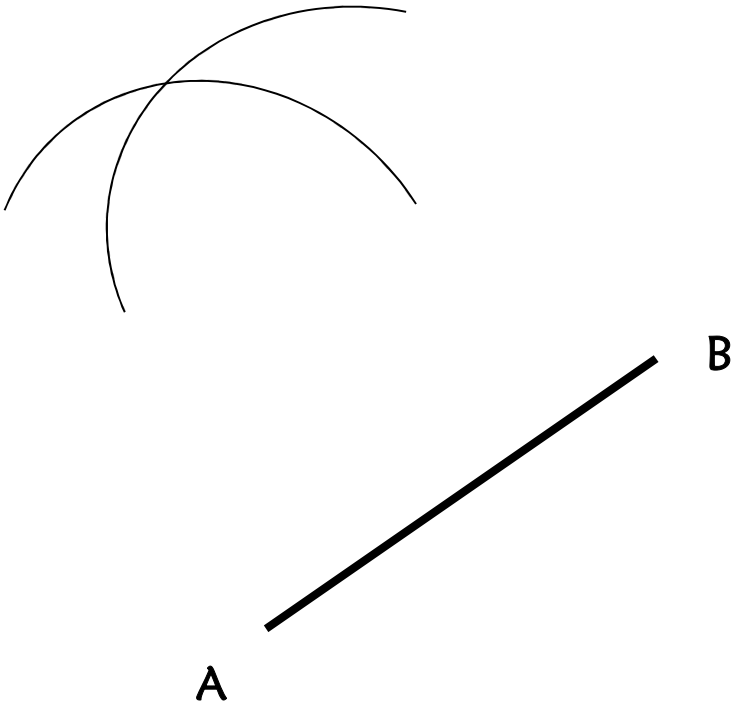

Instruments

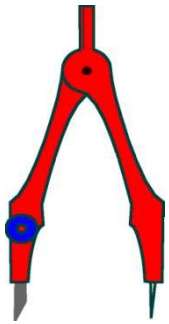

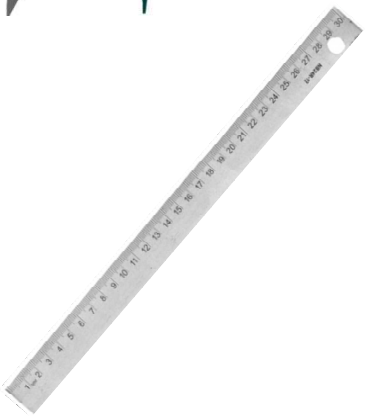

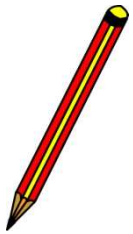

Construisons un triangle isocèle ABC, tel que AB = 3 cm, AC = 5 cm et BC = 5 cm.

L'intersection des arcs de cercle forme le point C, que je nomme.

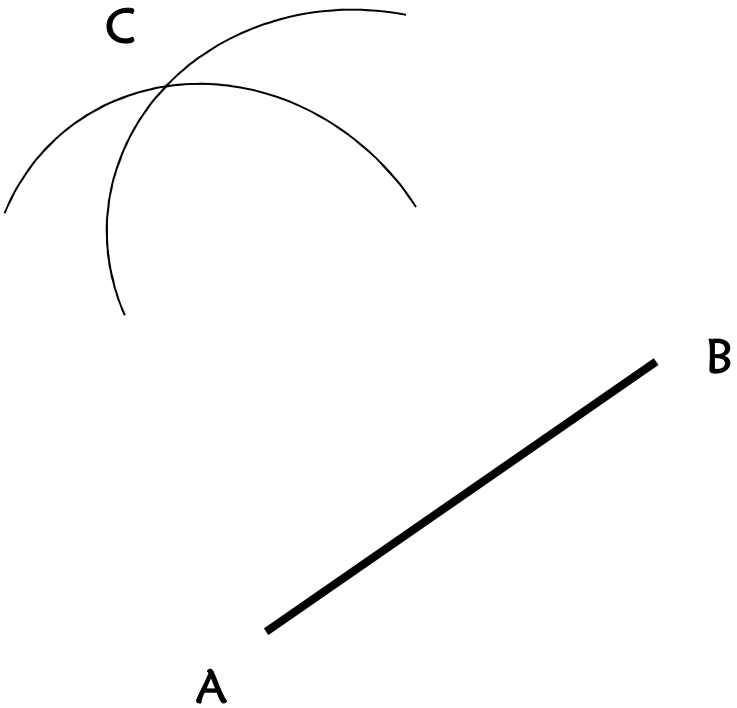

Instruments

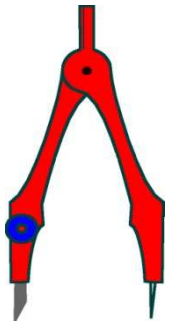

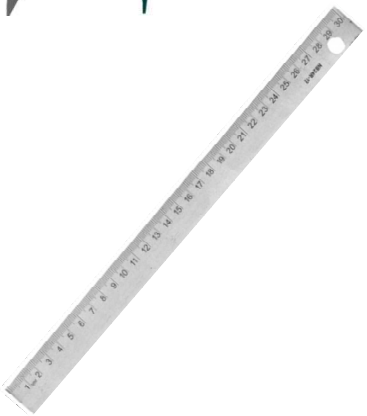

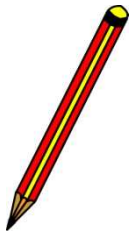

Construisons un triangle isocèle ABC, tel que AB = 3 cm, AC = 5 cm et BC = 5 cm.

Je n'ai plus qu'à tracer [AC], puis [BC], et le tour est joué !

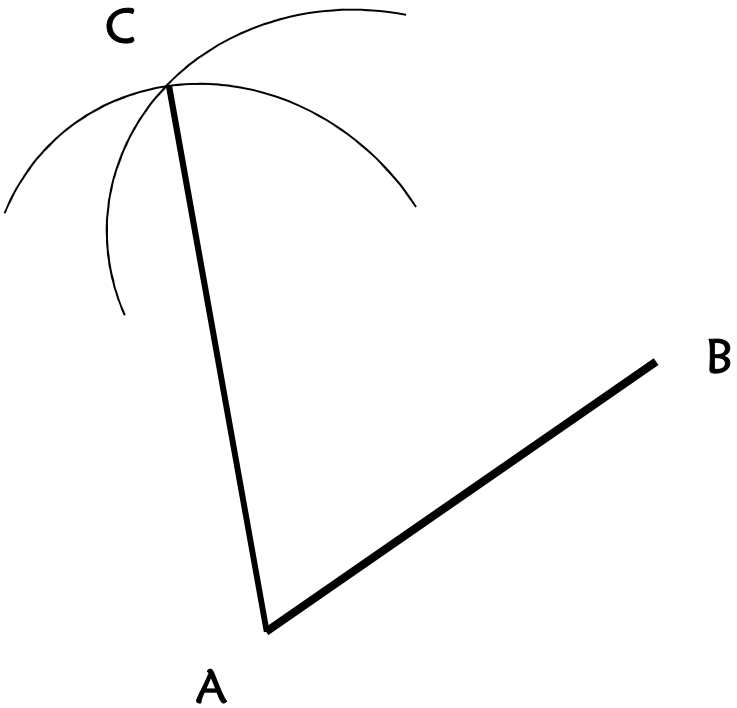

Instruments

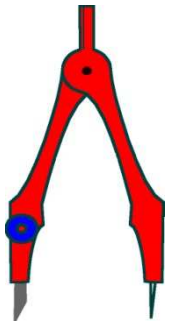

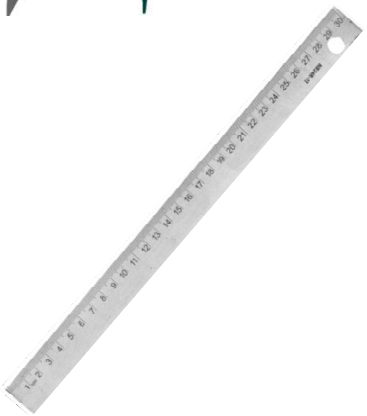

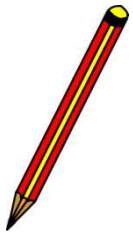

Construisons un triangle isocèle ABC, tel que AB = 3 cm, AC = 5 cm et BC = 5 cm.

Je n'ai plus qu'à tracer [AC], puis [BC], et le tour est joué !

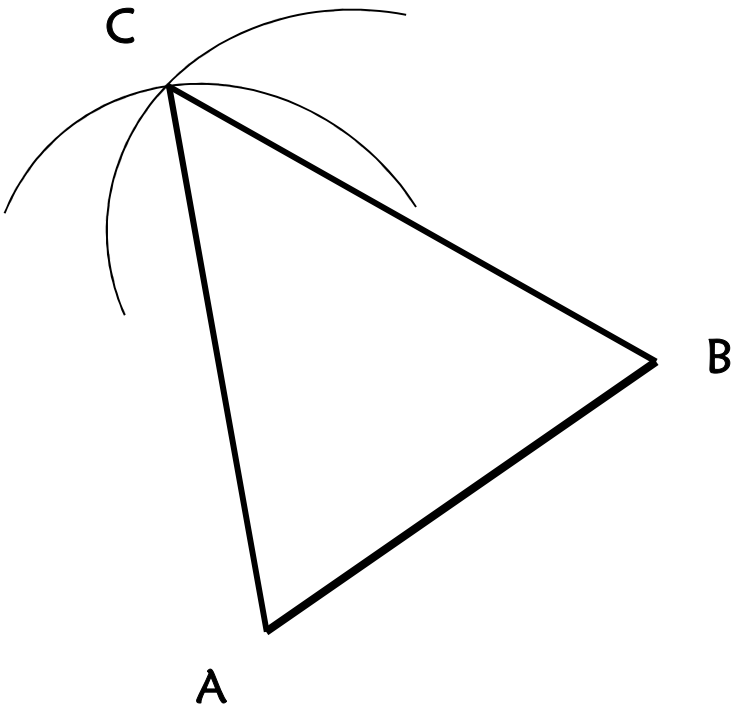

Instruments

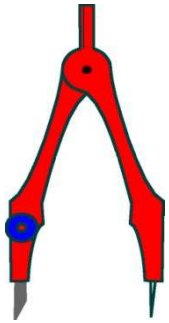

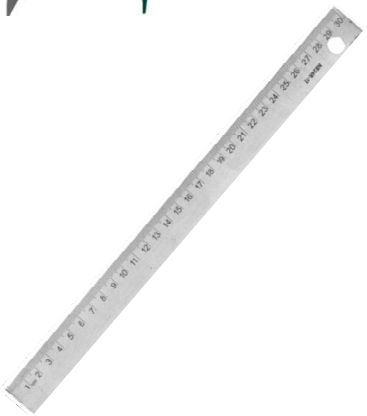

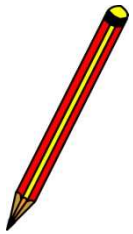

Pour un triangle équilatéral…

… je prends le même écartement que la longueur du premier côté.

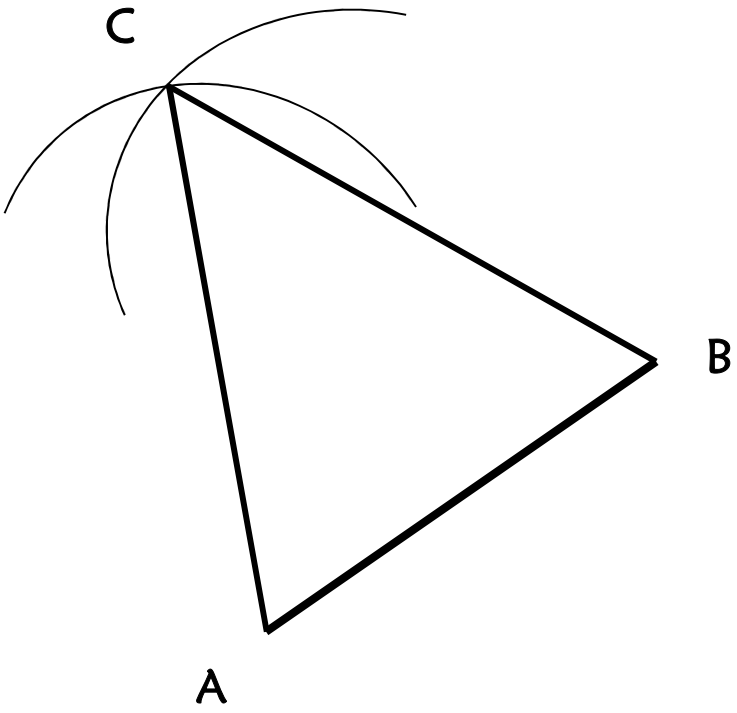

Instruments

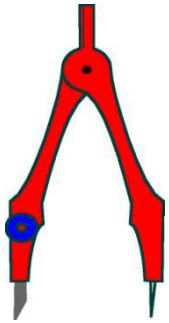

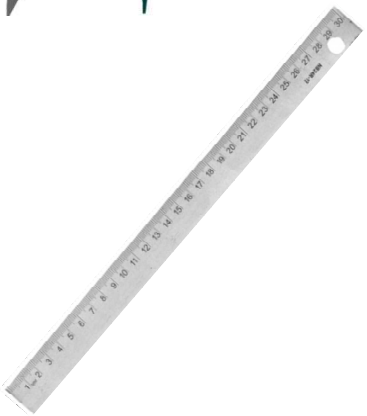

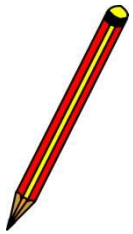

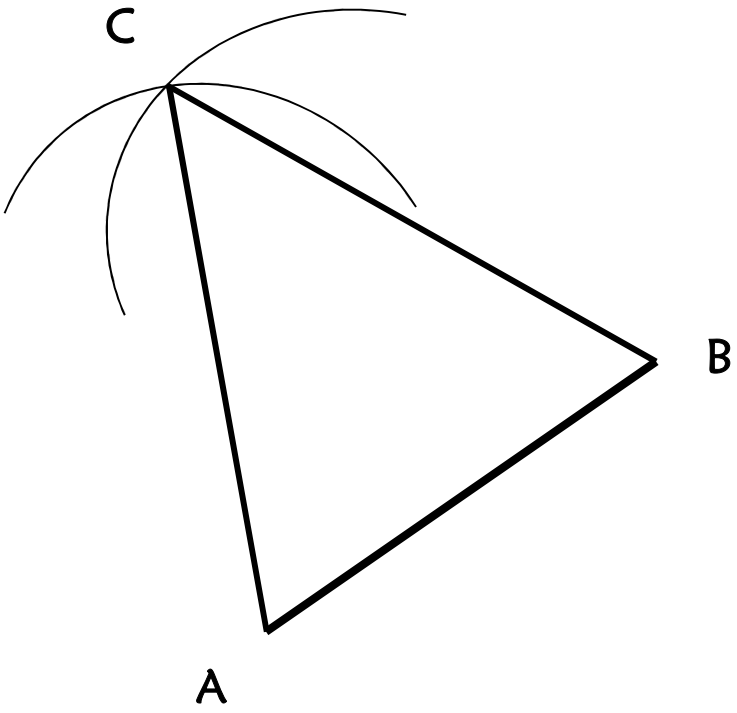

Pour un triangle quelconque …

… je change d'écartement pour chaque côté.